Robot Maths - Multiplying by 10, 100 and 1000

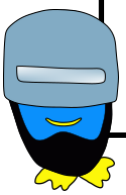

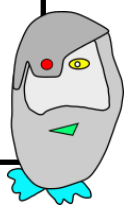

Example

1) Write the number in the place value grid

10,000s	1,000s	100s	10s	1s	0.1s	0.01s

2) Are you multiplying by 10, 100 or 1,000?

10

Move each digit **one** place to the **left**

100

Move each digit **two** places to the **left**

1,000

Move each digit **three** places to the **left**

3) Make your final answer clear using a full number sentence

© Adam Up Maths

Robot Maths - Multiplying by 10, 100 and 1000

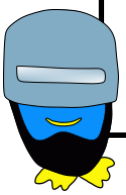

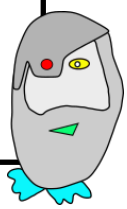

Example

1) Write the number in the place value grid

10,000s	1,000s	100s	10s	1s	0.1s	0.01s

2) Are you multiplying by 10, 100 or 1,000?

10

Move each digit **one** place to the **left**

100

Move each digit **two** places to the **left**

1,000

Move each digit **three** places to the **left**

3) Make your final answer clear using a full number sentence

© Adam Up Maths