Robot Maths - Pythagoras' Theorem

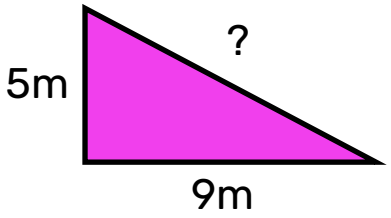

We use **Pythagoras' Theorem** to work out a **missing length** of a **right-angled triangle**.

Are you trying to work out the longest side?

Yes

1) Square the two shorter sides
2) **Add** the results together
3) Find the square root
4) Round your answer appropriately and use the correct unit

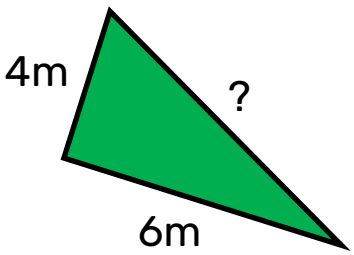

Example

1)

2)

3)

4)

No

1) Square the two shorter sides
2) Take the bigger result and **subtract** the smaller result
3) Find the square root
4) Round your answer appropriately and use the correct unit

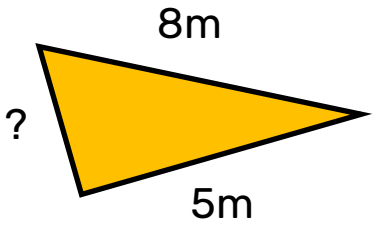

Example

1)

2)

3)

4)

© Adam Up Maths