Robot Maths - Angles on a straight line

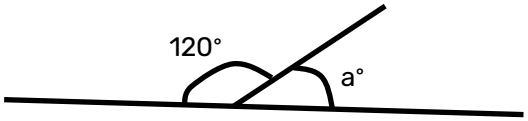

What is the size of the angle marked 'a'?

1) There are 180° in a half turn (or a straight line). To find the missing angle, do **'180 - any angles you've been given'**

2) Make your final answer clear using a full sentence

© Adam Up Maths

Robot Maths - Angles on a straight line

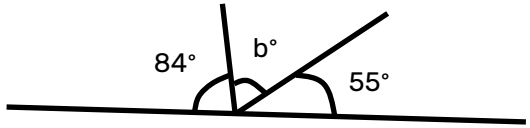

What is the size of the angle marked 'a'?

1) There are 180° in a half turn (or a straight line). To find the missing angle, do **'180 - any angles you've been given'**

2) Make your final answer clear using a full sentence

© Adam Up Maths